Counting Objects

Name:

Count the amount of each of the different objects.

1) 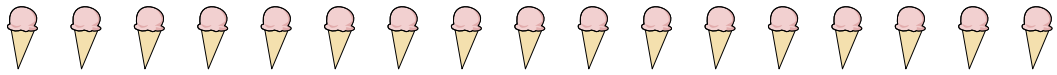

2) 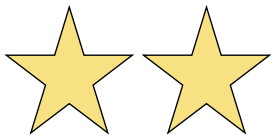

3) 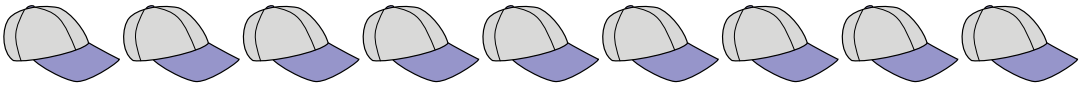

4) 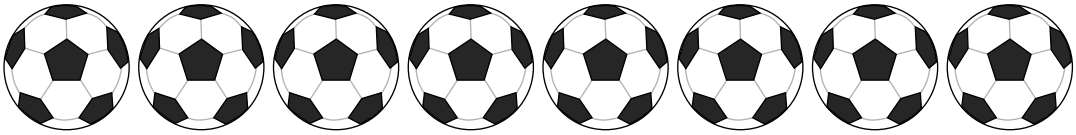

5) 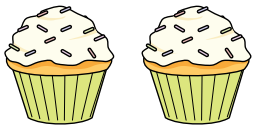

6) 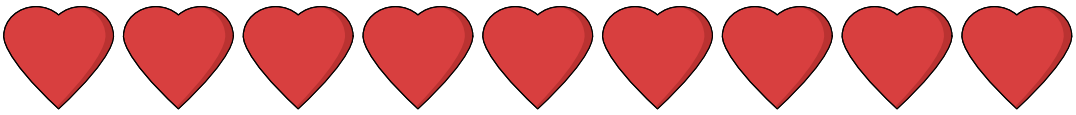

7) 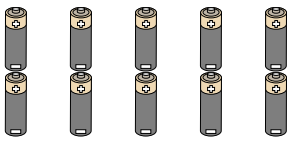

8) 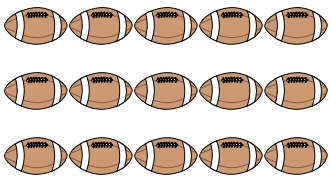

9) 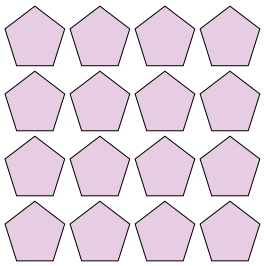

Answers

1. _____
2. _____
3. _____
4. _____
5. _____
6. _____
7. _____
8. _____
9. _____

1-9	89	78	67	56	44	33	22	11	0

Counting Objects

Name: **Answer Key**

Count the amount of each of the different objects.

1)

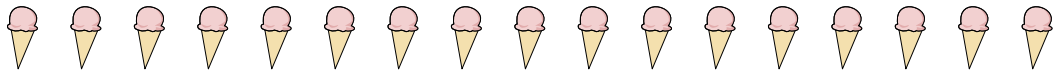

2)

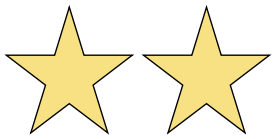

3)

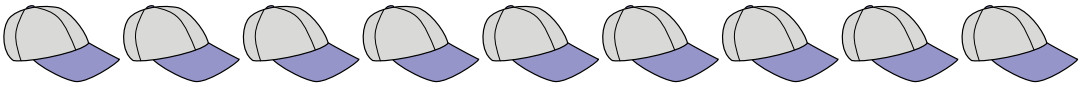

4)

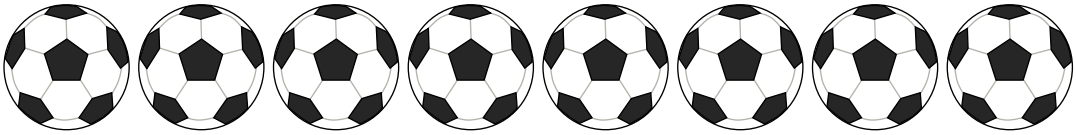

5)

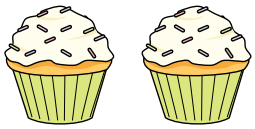

6)

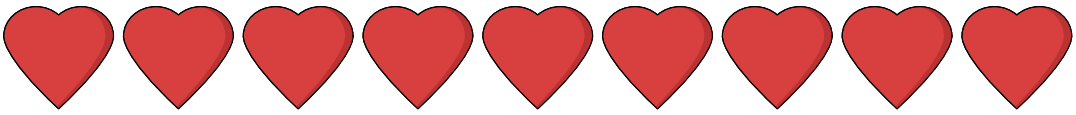

7)

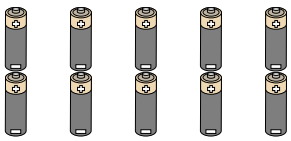

8)

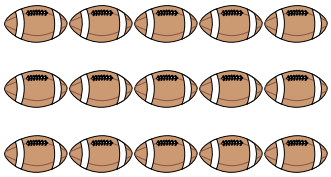

9)

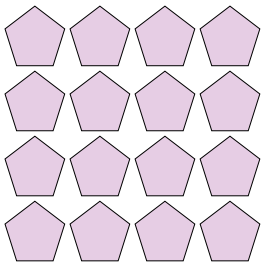

Answers

1. 17
2. 2
3. 9
4. 8
5. 2
6. 9
7. 10
8. 15
9. 16

1-9	89	78	67	56	44	33	22	11	0